Name: _____ Period: _____

Factors affecting climate practice quiz (14.1)

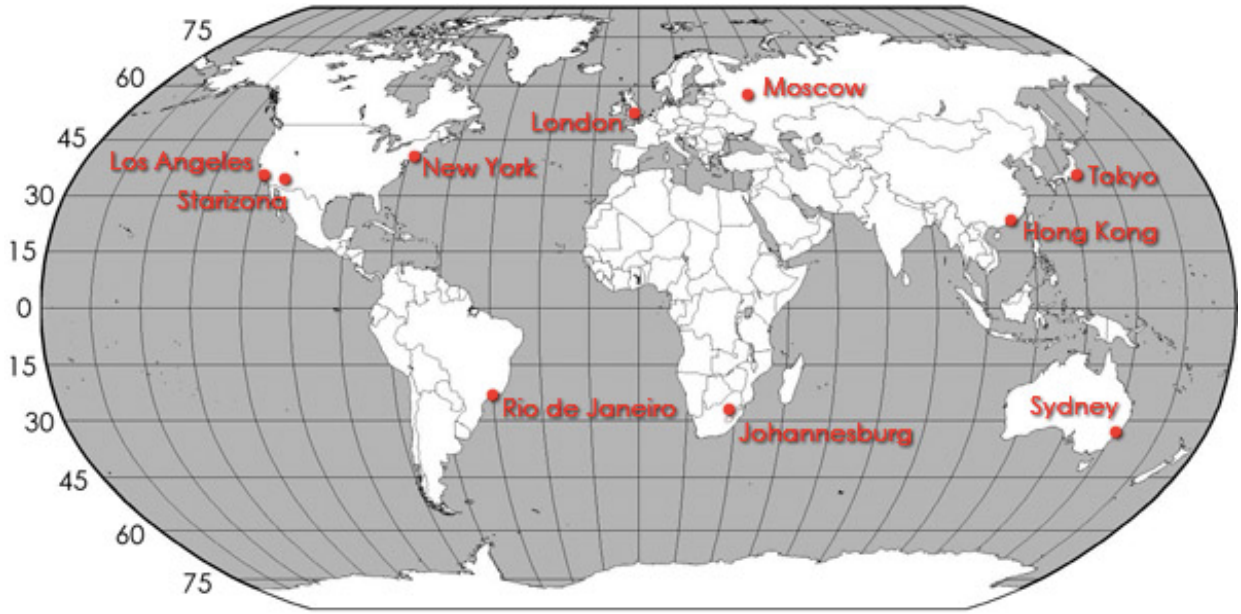

Using the world map above, answer questions #1-3

1. Which location(s) would have a warm climate, there are 2 best answers?

2. Which location has their winter season from June-August?

3. Which location would have the coldest climate?

4.

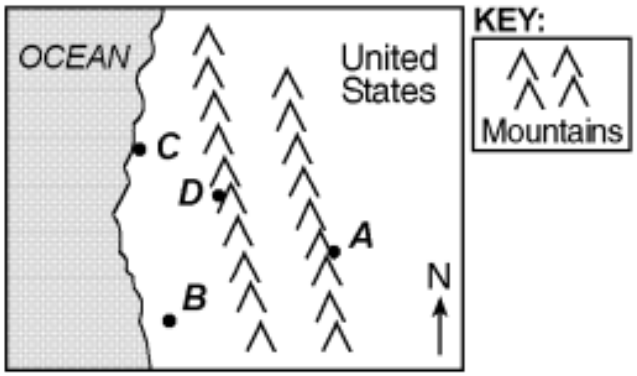

The map below shows the location of 4 cities (A, B, C, D) in the western United States where prevailing winds are from the southwest.

Which city likely receives the least amount of average yearly precipitation?

_____

5.

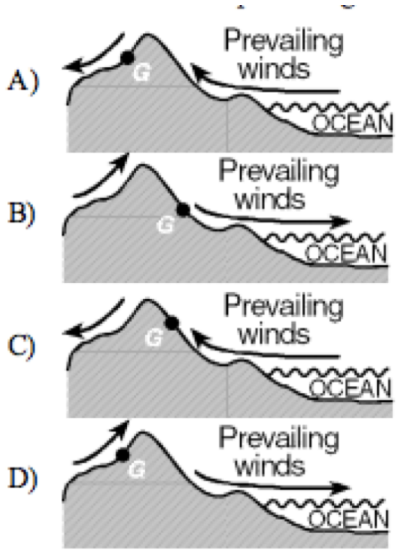

Location G has a cold, humid climate. Which profile best represents the position of location G with respect to the mountains and prevailing winds? _____

6.

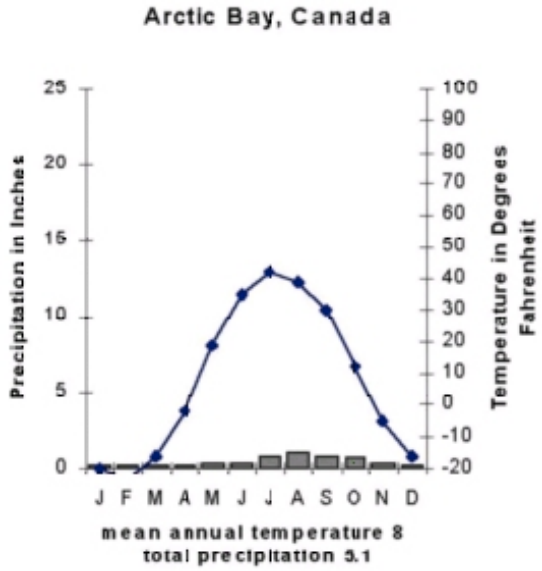

The graph below shows the monthly air temperature and amount of precipitation for a location on the map.

Tundra

Describe the following features of the climate graph:

temperature: _____

_____

precipitation: _____

_____

7.

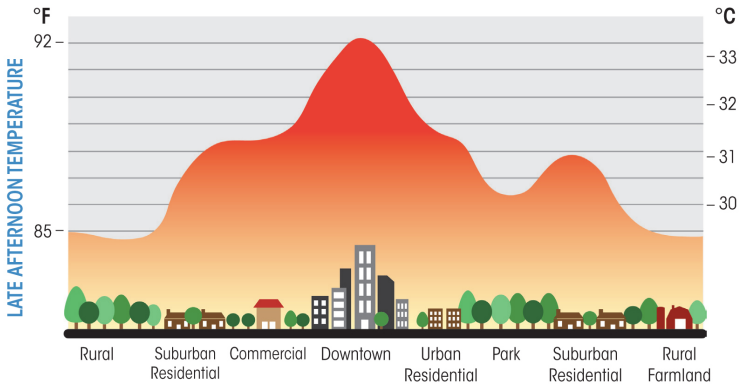

Study the graph to the right. Describe how an urban heat island (or a large city) can be a microclimate.